2 Hur många prickar är det tillsammans?

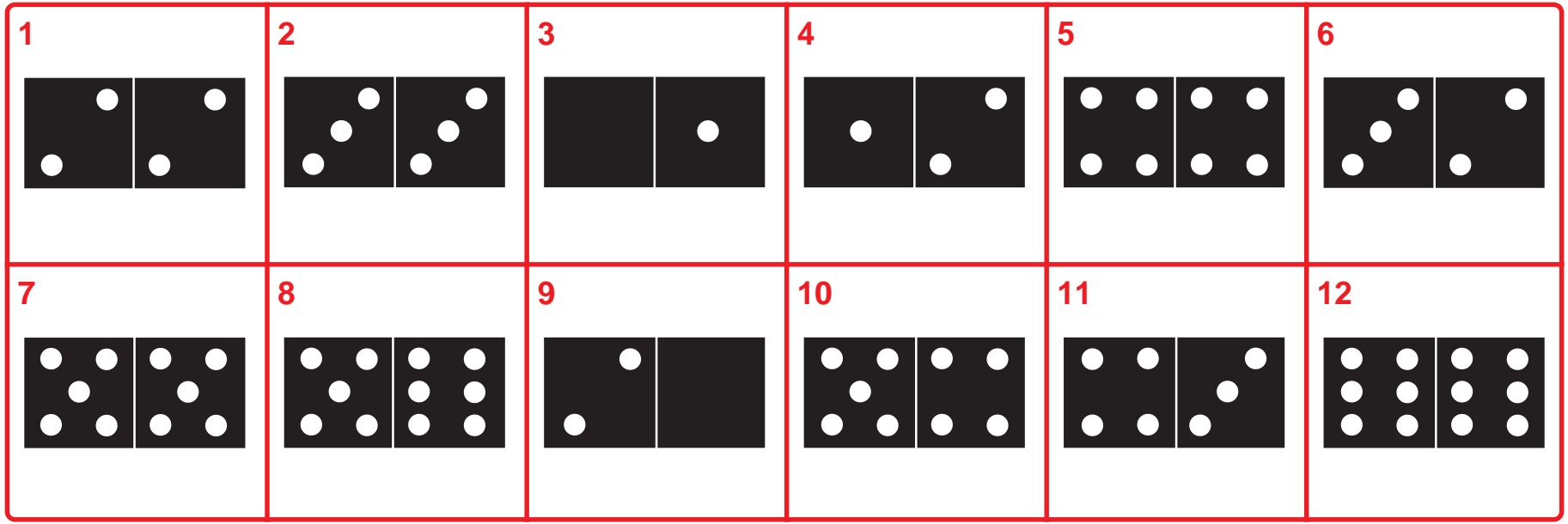

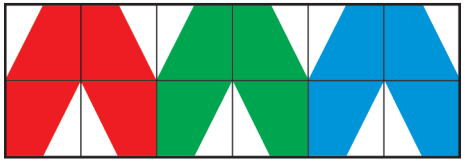

1 1	2 2	3 3	4 4	5 5	6 6
7 7	8 8	9 9	10 10	11 11	12 12