## 3 Vilken flagga hör till vilket land?

| | | | | | |
|---|---|---|---|---|---|
| 1 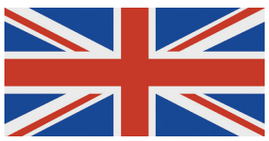 | 2 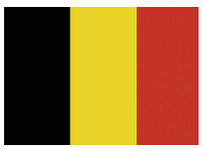 | 3 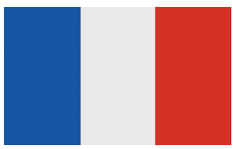 | 4 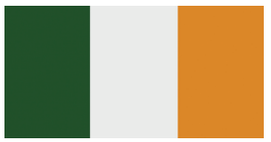 | 5 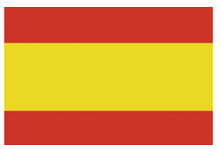 | 6 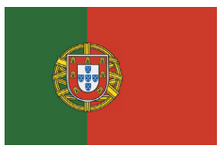 |
| 7 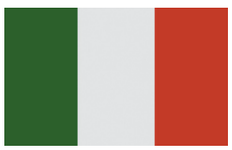 | 8 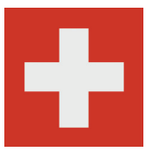 | 9 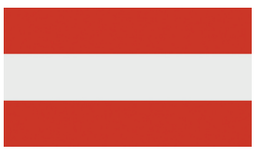 | 10 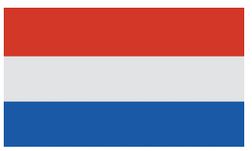 | 11 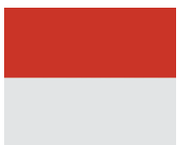 | 12 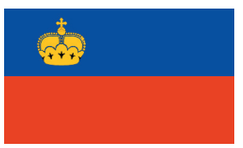 |

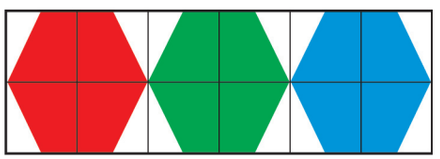

| | | | | | |
|---|---|---|---|---|---|
| 1 Österrike | 2 Frankrike | 3 Stor-britannien | 4 Irland | 5 Belgien | 6 Portugal |
| 7 Monaco | 8 Spanien | 9 Luxemburg | 10 Italien | 11 Schweiz | 12 Liechtenstein |

## 4 Vad heter huvudstaden i dessa länder?

| | | | | | |
|---|---|---|---|---|---|
| 1 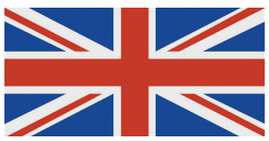 | 2 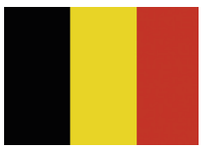 | 3 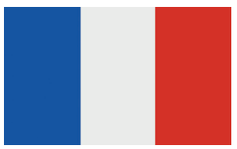 | 4 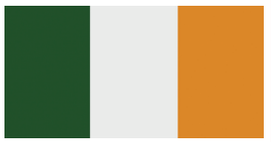 | 5 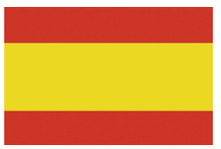 | 6 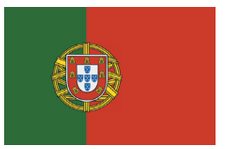 |
| 7 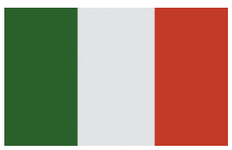 | 8 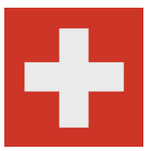 | 9 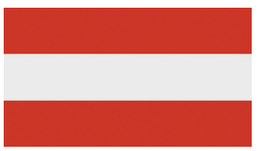 | 10 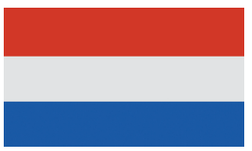 | 11 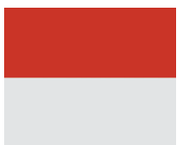 | 12 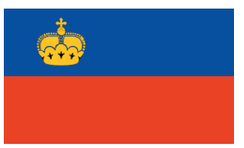 |

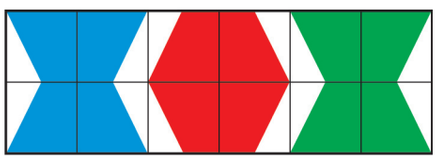

| | | | | | |
|---|---|---|---|---|---|
| 1 Bern | 2 Vaduz | 3 Wien | 4 Paris | 5 Luxemburg | 6 Rom |
| 7 Bryssel | 8 Lissabon | 9 Monaco | 10 Madrid | 11 London | 12 Dublin |

# 9 Nordiska- och Östersjöländer

| | | | | | |
|---|---|---|---|---|---|
| 1 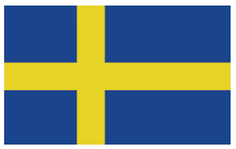 | 2 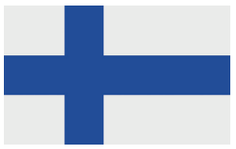 | 3 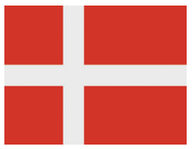 | 4 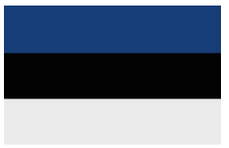 | 5 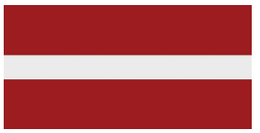 | 6 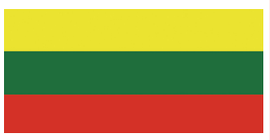 |
| 7 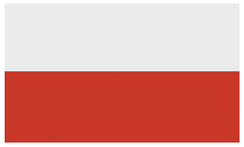 | 8 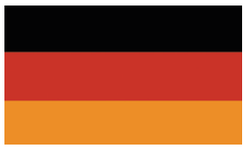 | 9 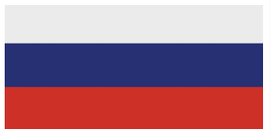 | 10 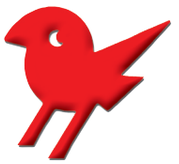 | 11 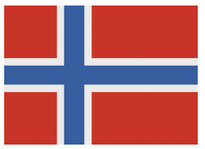 | 12 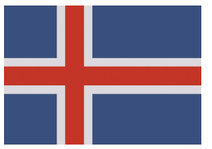 |

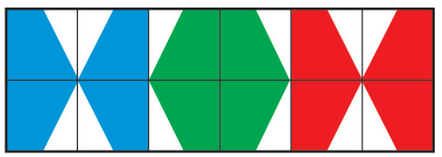

| | | | | | |
|---|---|---|---|---|---|
| 1 Litauen | 2 Finland | 3 Sverige | 4 Estland | 5 Danmark | 6 Ryssland |
| 7 Island | 8 Tyskland | 9 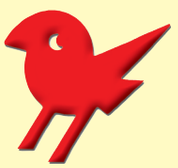 | 10 Polen | 11 Lettland | 12 Norge |